Breuken geometrisch weergegeven

1 Schrijf de volgende weergaven als een breuk en als tekst!

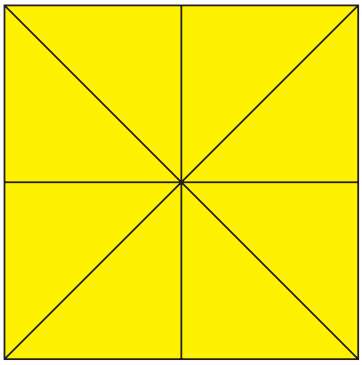

$\frac{1}{1}$ een heel

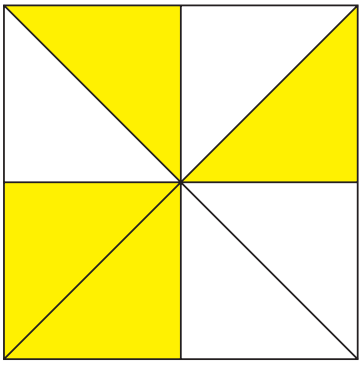

— _____

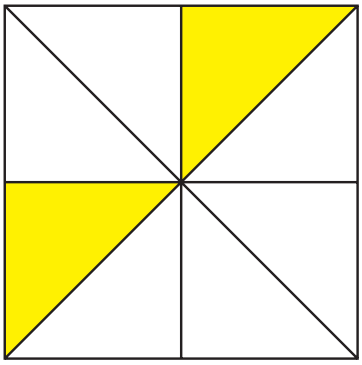

— _____

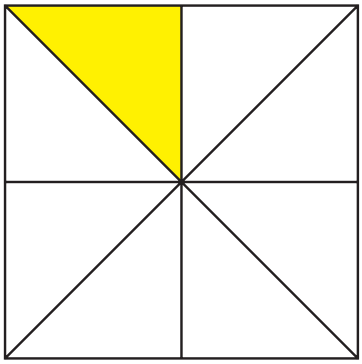

— _____

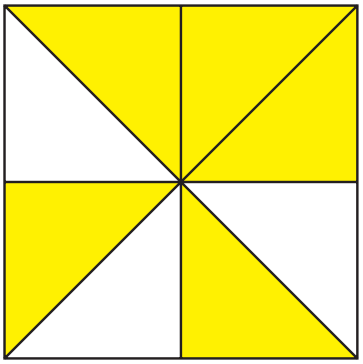

— _____

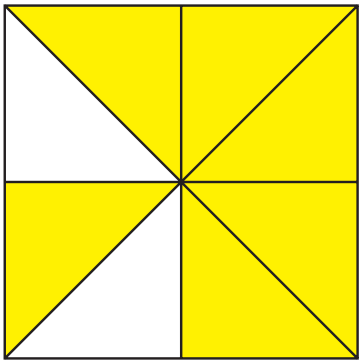

— _____

2 Je ziet glazen met een bepaalde hoeveelheid water erin. Welk breukdeel ontbreekt nog op een hele liter (tot het glas vol is)?

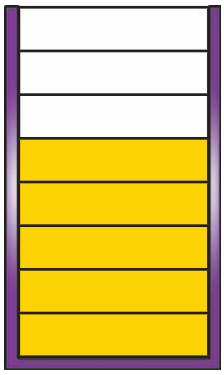

—

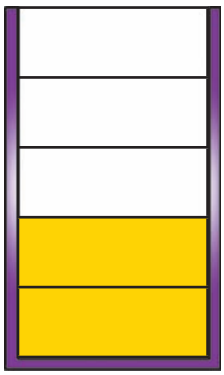

—

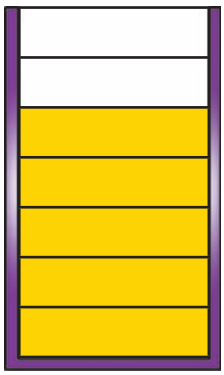

—

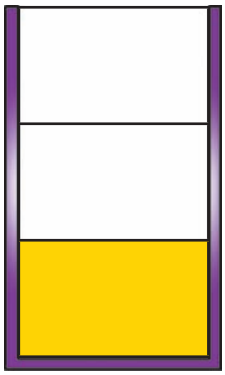

—

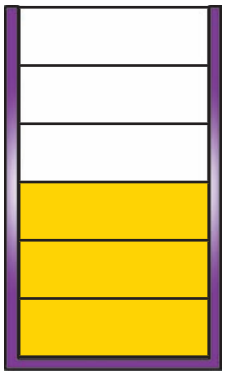

—

JI © Aduis