Brüche in Kreisen darstellen

Zeichne die einzelnen Bruchteile ein und male die Fläche aus, wie bei Beispiel eins.

Beispiel 1

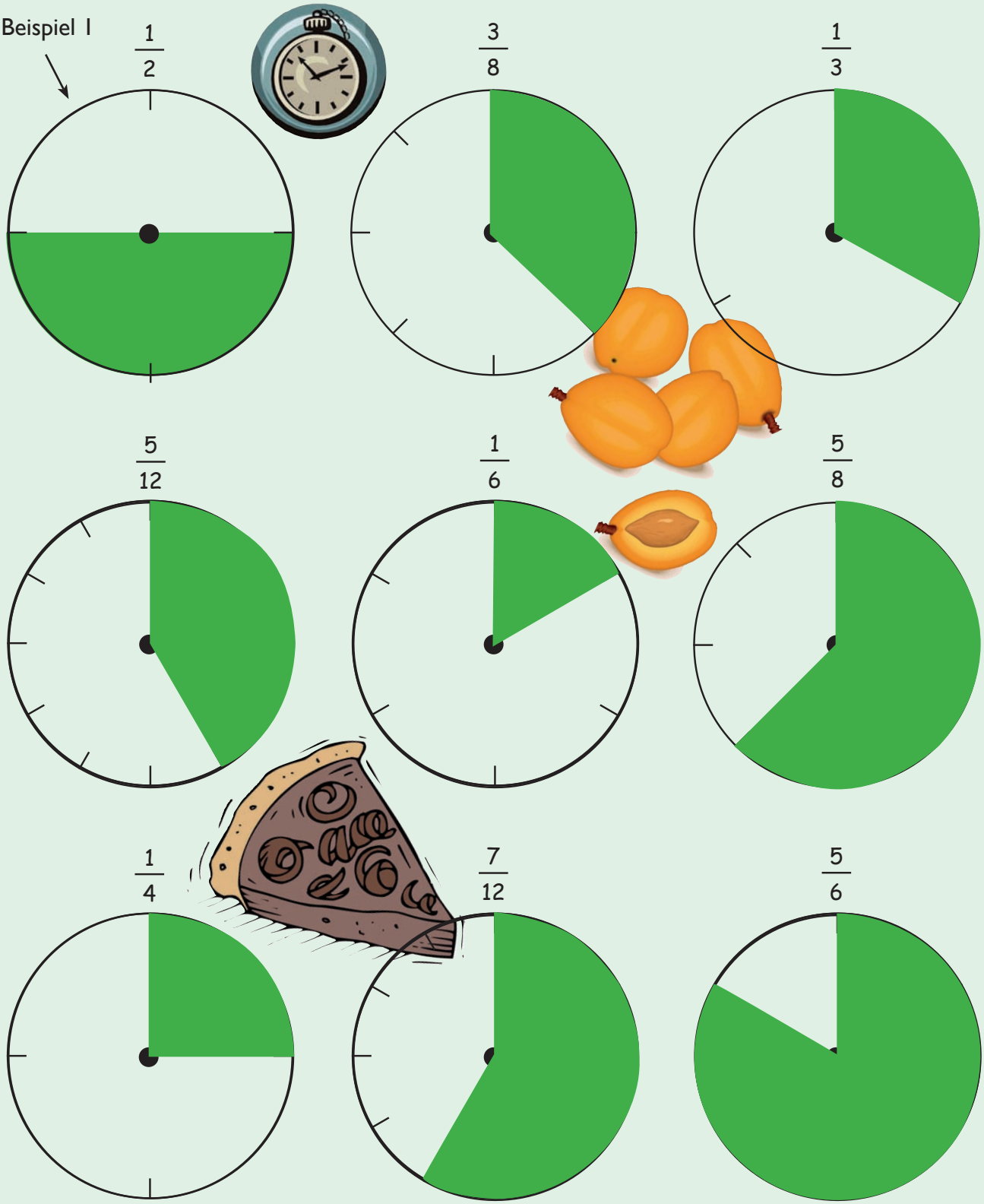

$\frac{1}{2}$

JI © Aduis