Eenvoudige optelsommen tot 4

Hoeveel erbij?
Teken de ontbrekende vormen in de vakjes.
Het getal eronder laat je zien, hoeveel vormen er in de tabel moeten staan.

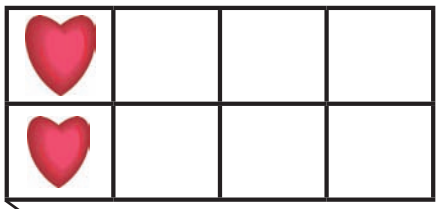

2

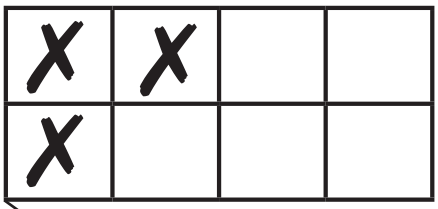

3

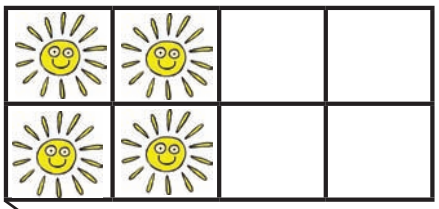

4

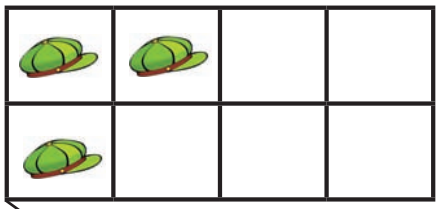

3

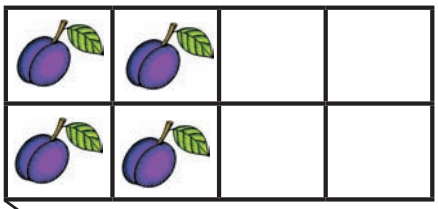

4

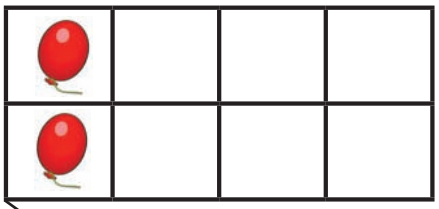

2

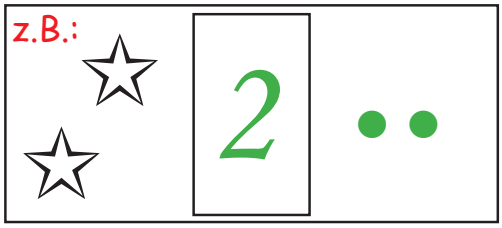

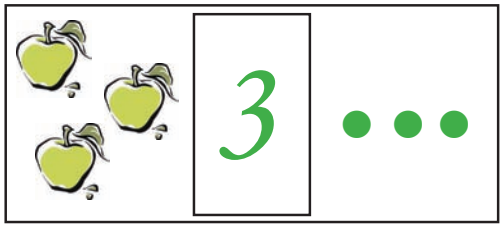

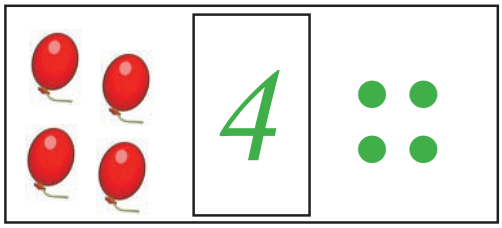

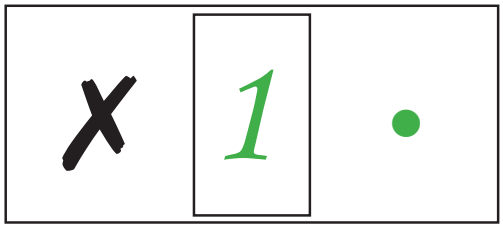

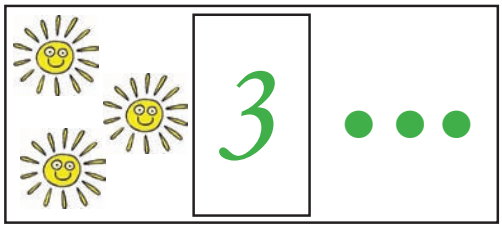

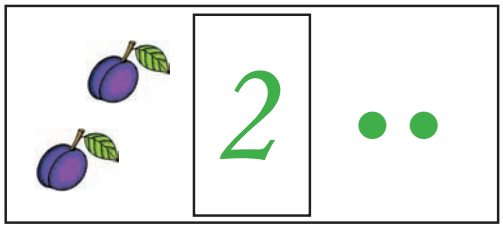

Schrijf het juist aantal vormen in de vakjes en teken het aantal in punten ernaast!

JI © Aduis

Werkblad

Aduis.com

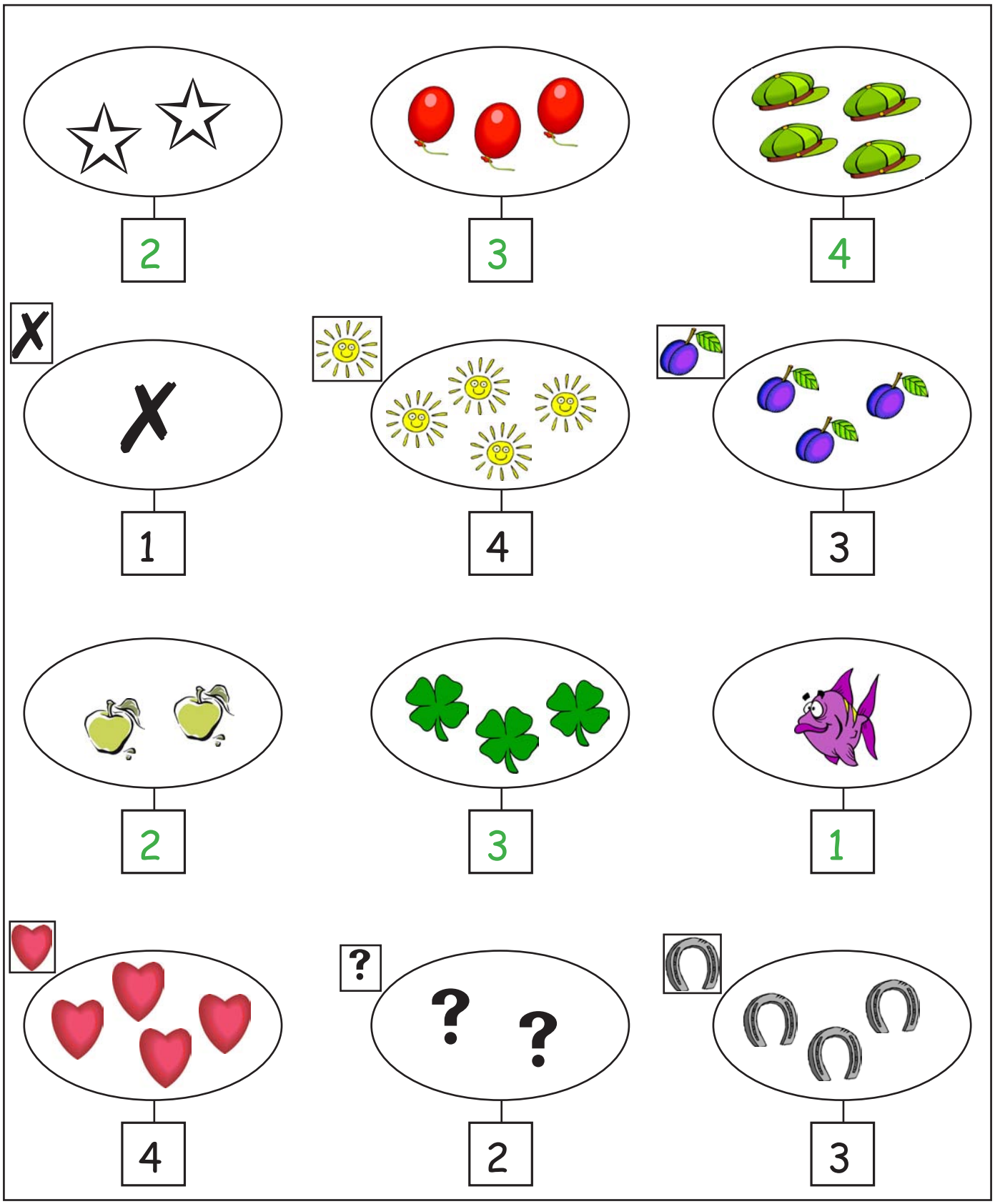

Kleur of schrijf het juiste aantal vormen in de ellips of in het vakje.

JI © Aduis