Eenvoudige telopgaven

Tel de vormen en figuren in de vakjes. Schrijf het aantal in de vierkante vakjes eronder.
In de cirkel schrijf je een +.

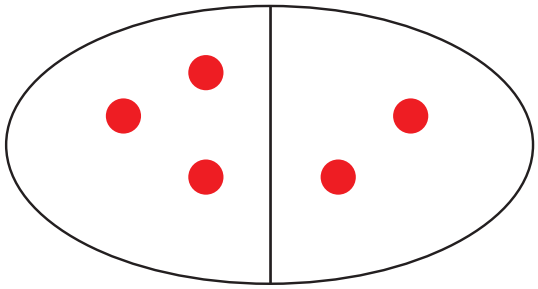

3 + 2

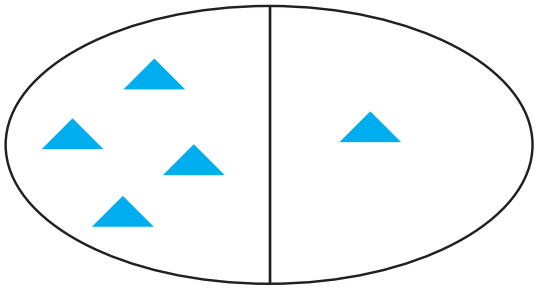

4 + 1

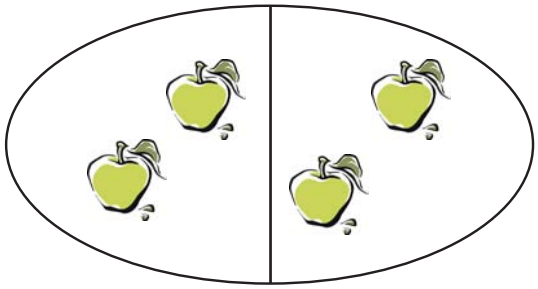

2 + 2

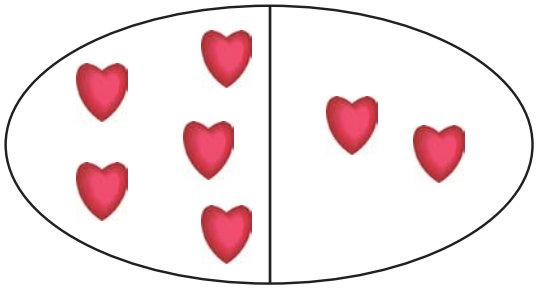

5 + 2

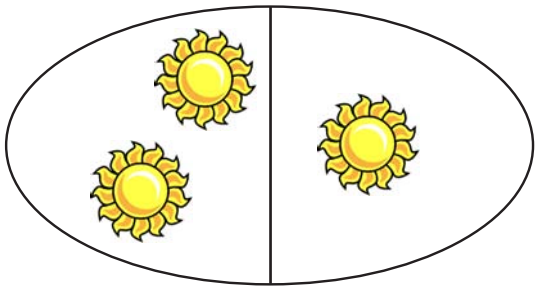

2 + 1

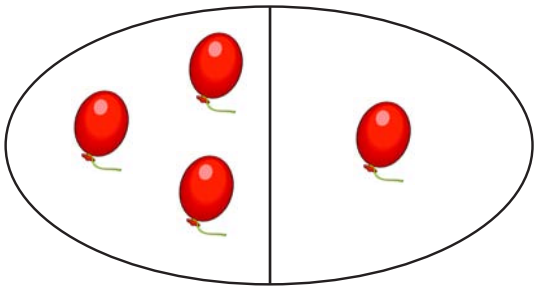

3 + 1

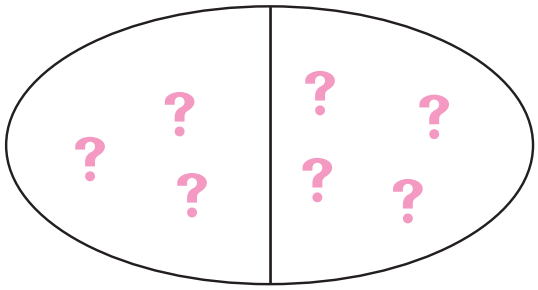

3 + 4

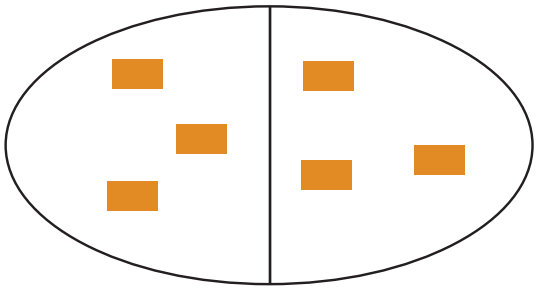

3 + 3

JI © Aduis