Einfache Orientierung

1.

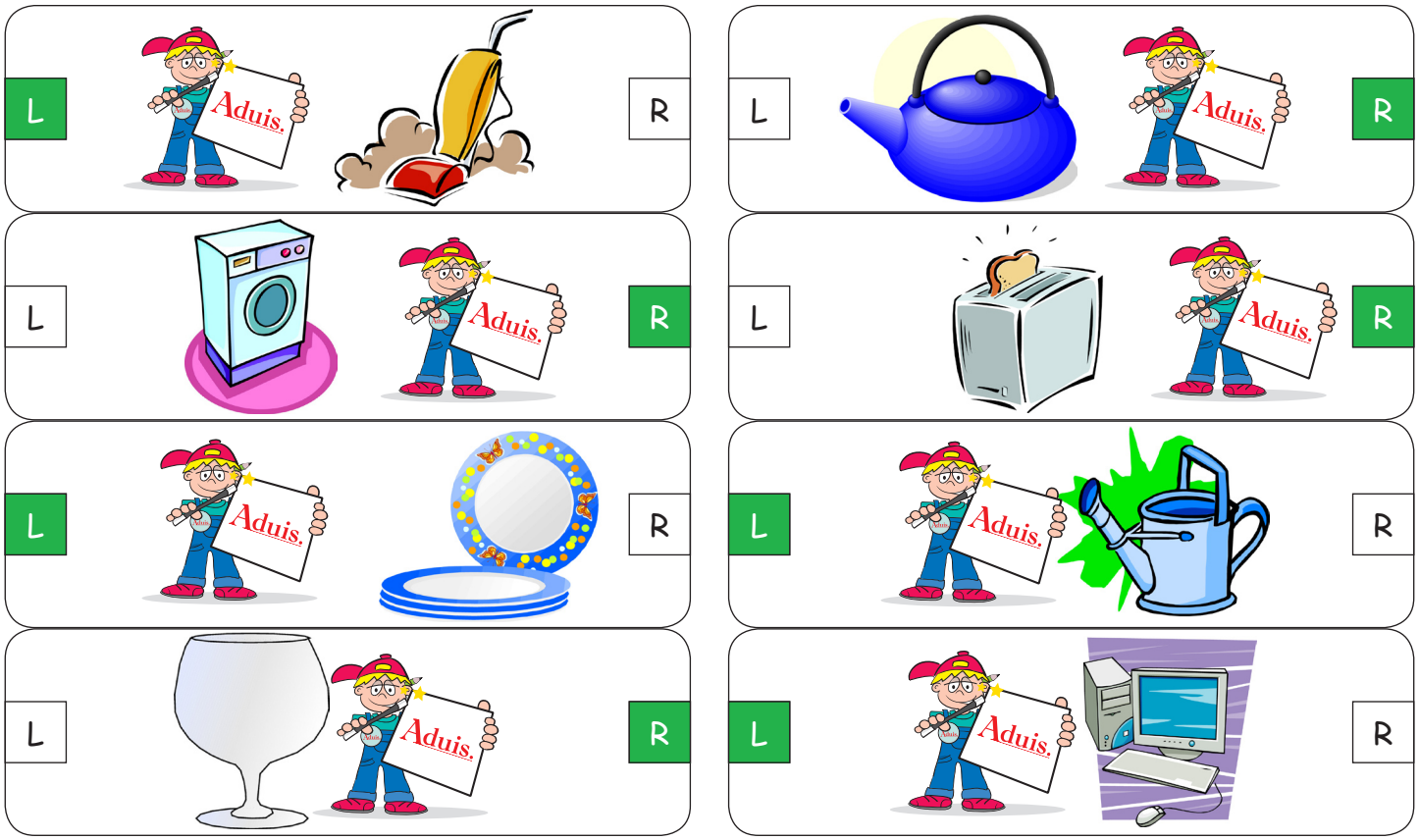

Wo siehst du das Männchen? Rechts oder links vom Gegenstand?

2.

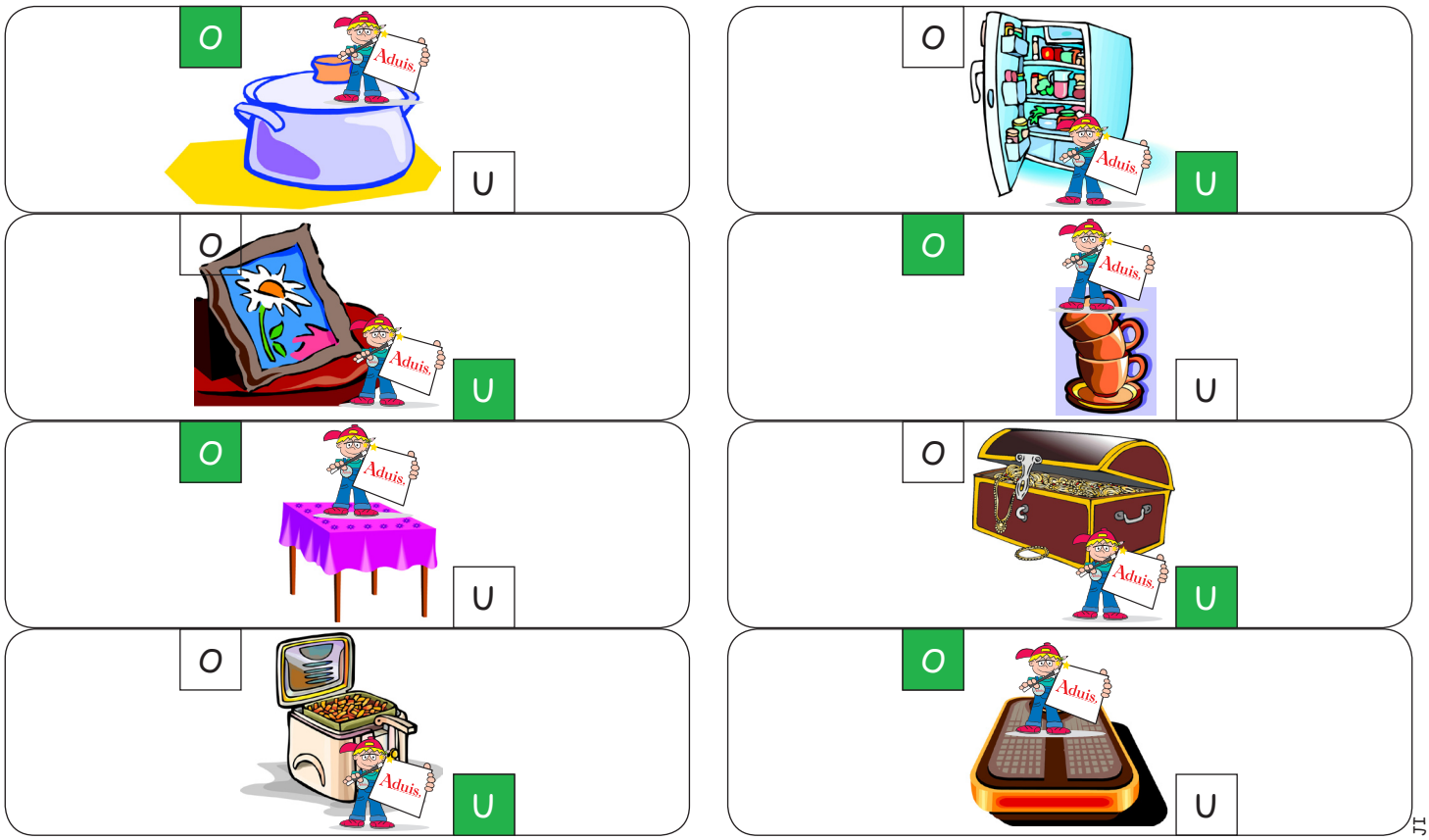

Wo steht das Männchen? Oben oder unten?

JI © Aduis