Het cijfer 4 schrijven

1. Schrijf verder:

4 . 4 . 4 . 4 . 4 . 4

4 . 4 . 4 . 4 . 4 . 4 . 4 . 4 . 4 . 4 . 4 . 4

4 . 4 . 4 . 4 . 4 . 4 . 4 . 4 . 4 . 4 . 4 . 4 . 4 . 4 . 4 . 4 . 4 . 4 . 4 . 4 . 4 . 4 . 4 . 4

2.

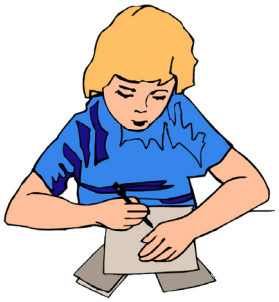

Buren vinden:

1 — 2 — 3 — 4

1 — 2 — 3 — 4

1 — 2 — 3 — 4

4 — 3 — 2 — 1

4 — 3 — 2 — 1

1 — 2 — 3 — 4

4 — 3 — 2 — 1

4 — 3 — 2 — 1

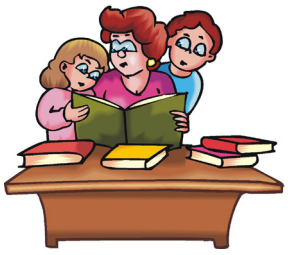

3.

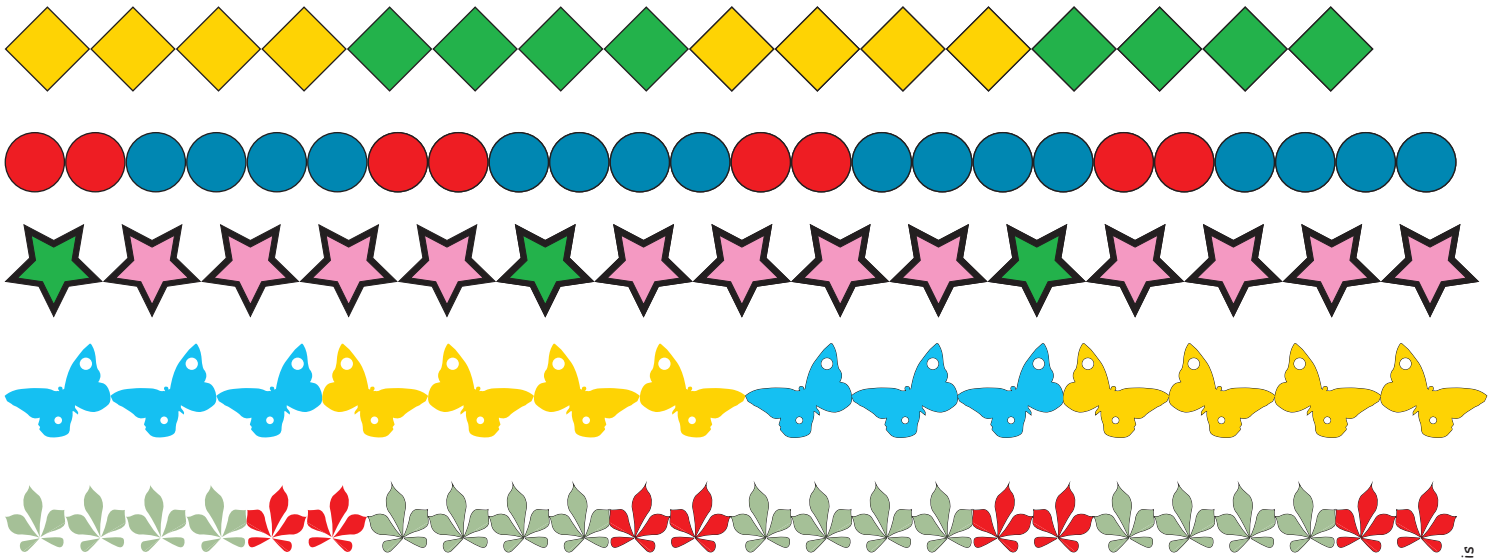

Vervolledig de reeksen:

JI © Aduis